Flashback 4

Year 4 | Week 4 | Day 5

1)

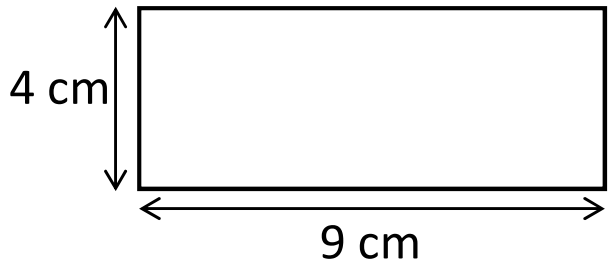

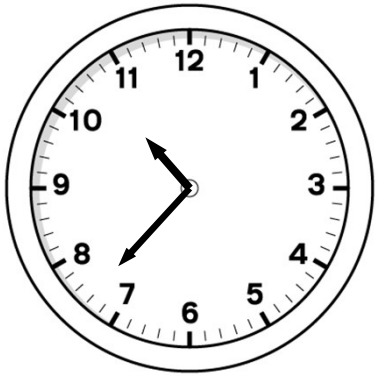

Work out the perimeter.

2) ☐ km ☐ m = 2,056 m

3) 158 × 3 = ☐

4)

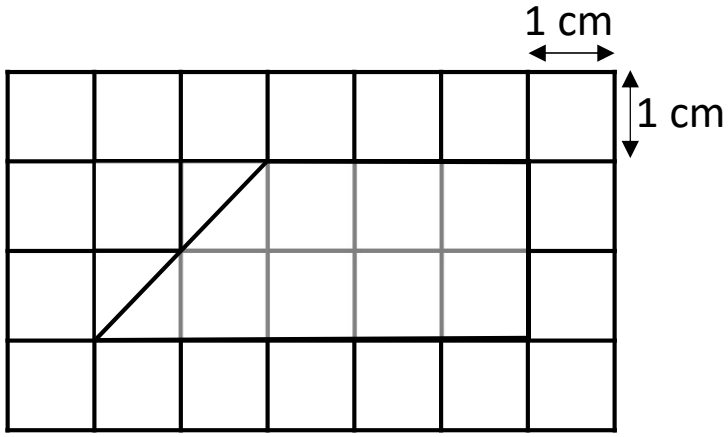

What is the area of the blue shape?

© White Rose Education 2024

Flashback 4

Year 4 | Week 4 | Day 5

1) Work out the perimeter.

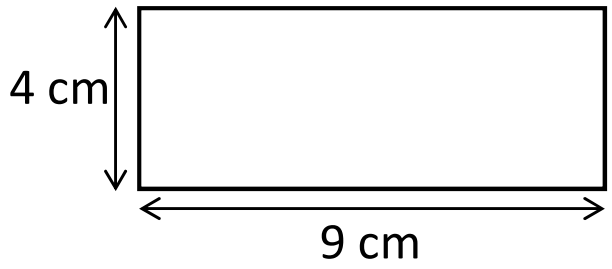

26 cm

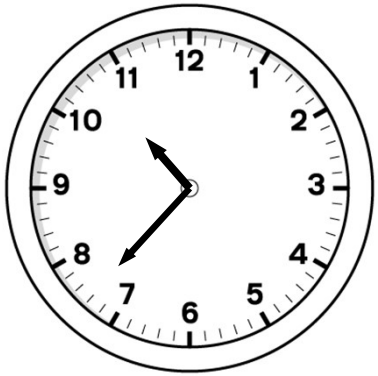

2) $\boxed{2}$ km $\boxed{56}$ m = 2,056 m

3) $158 \times 3 = \boxed{474}$

4)

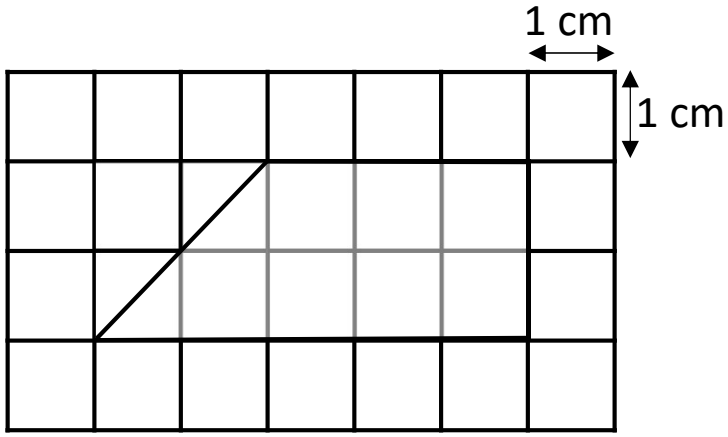

What is the area of the blue shape?

8 cm^2

© White Rose Education 2024